Capacity: Which object holds more / less?

Grade 1 Measurement Worksheet

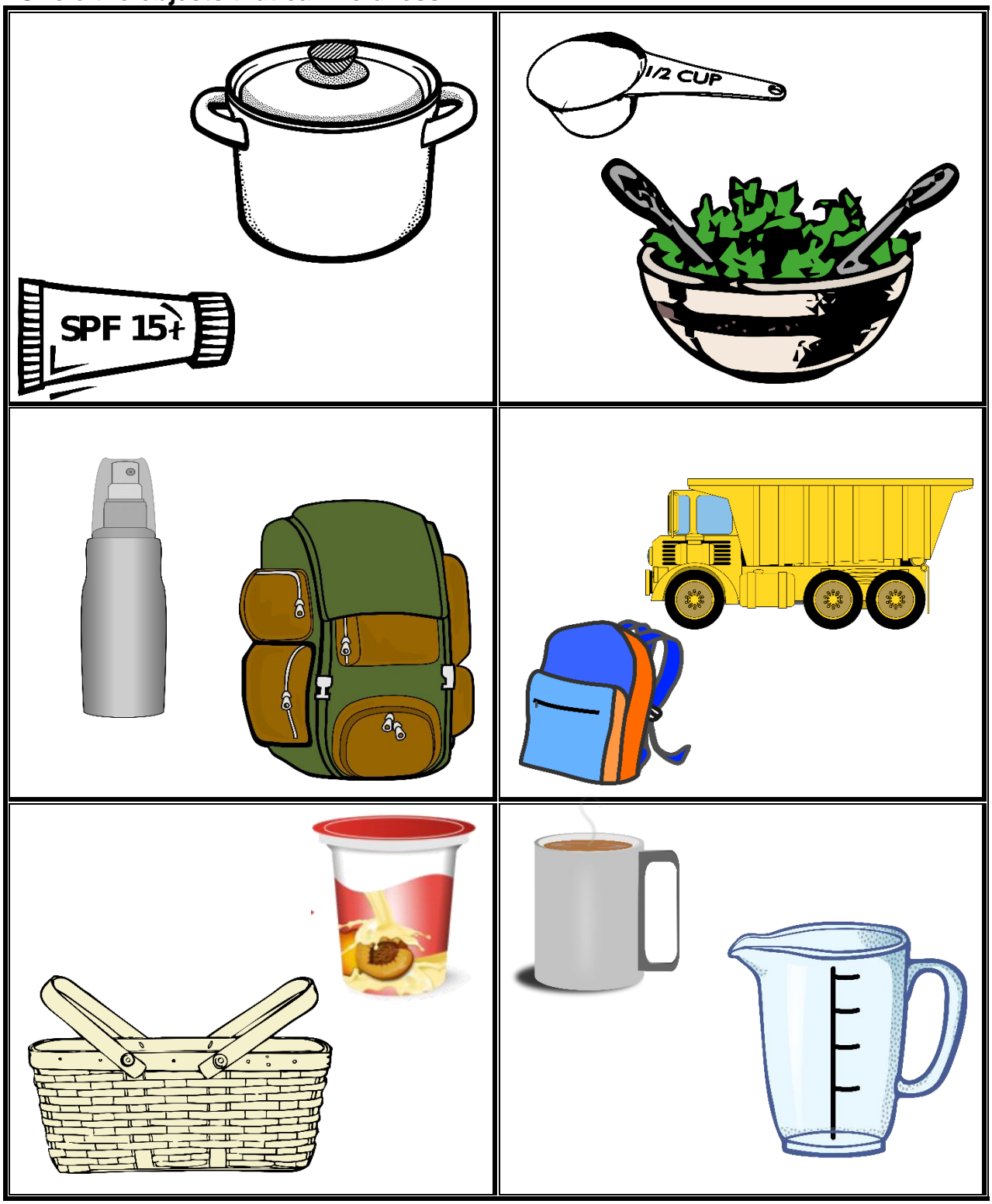

Circle the objects that can hold less.

Answers

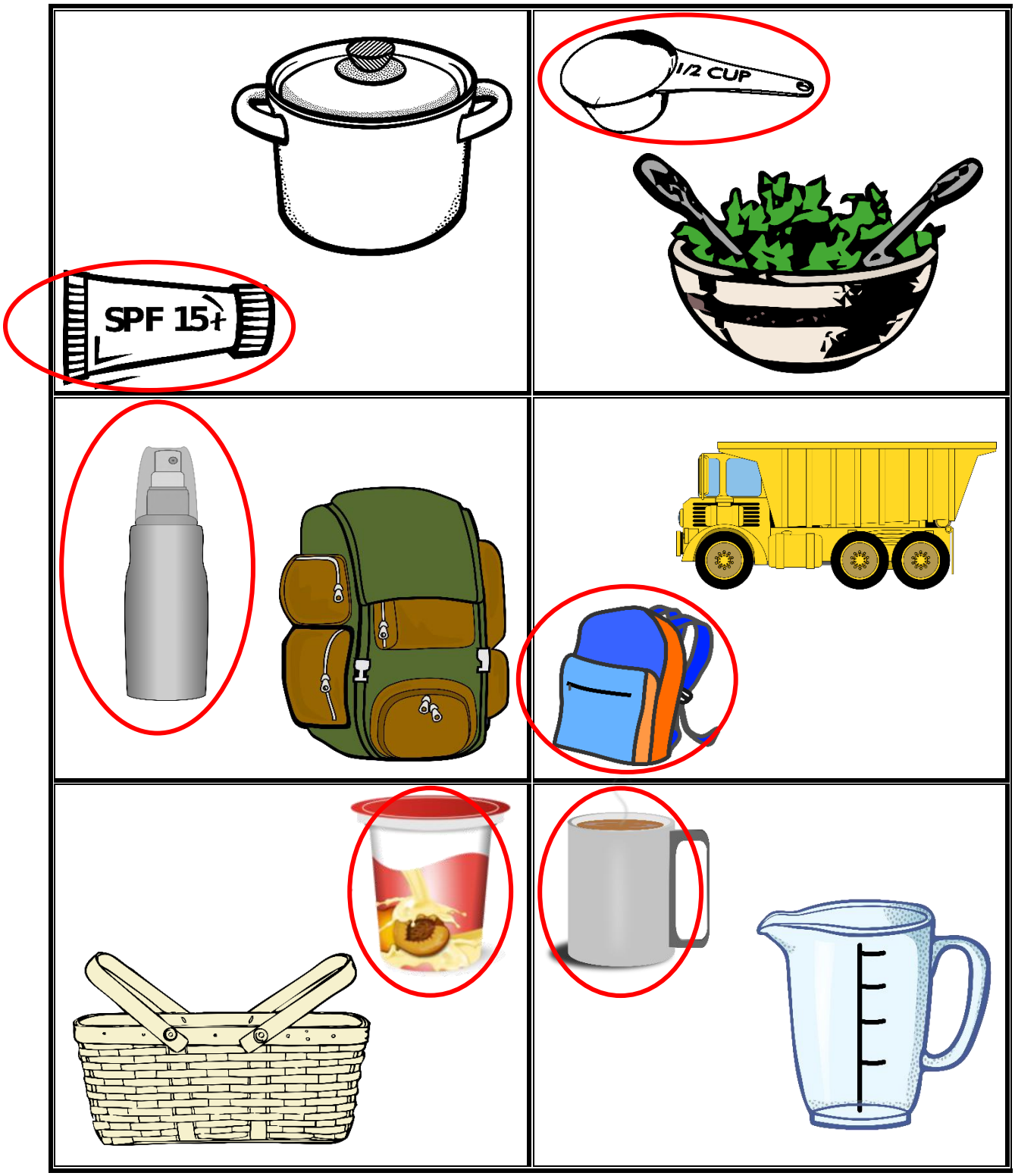